Check Gradebook

to see if your <u>math grades</u> are correct.

HW

Formative Can redo to raise grade to 100%

Summative Can retake to raise grade to 85%

Quiz

Answers to the Quiz

1) 59.25 2) 30.78

3) 30.04 4) 7.44

5) 93.88

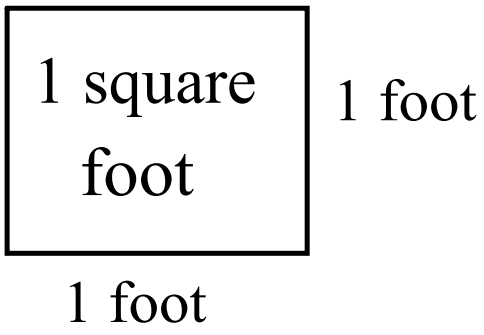

Each tile on our floor is a square foot.

Draw one square inch.

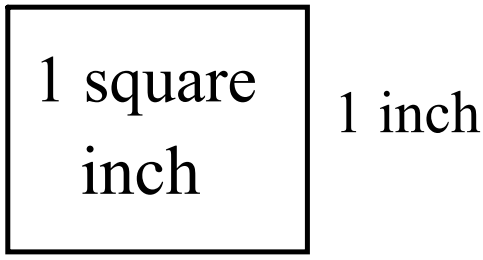

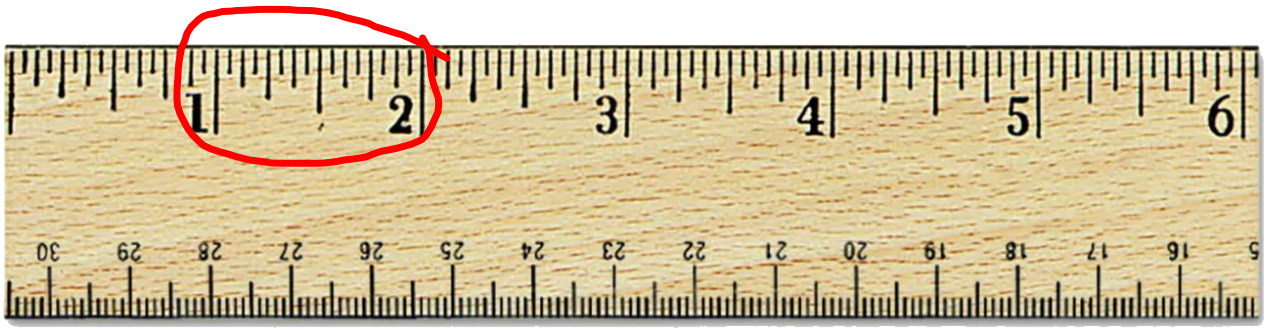

Draw one square centimeter.

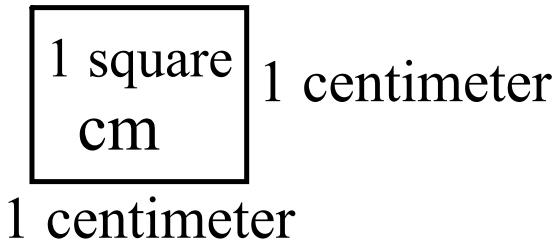

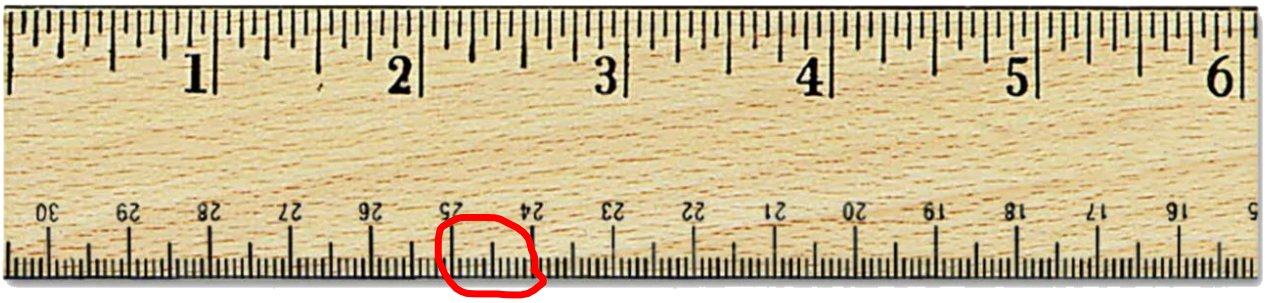

How many square centimeters will fill a rectangle that 5 centimeters by 3 centimeters? Sketch the situation.

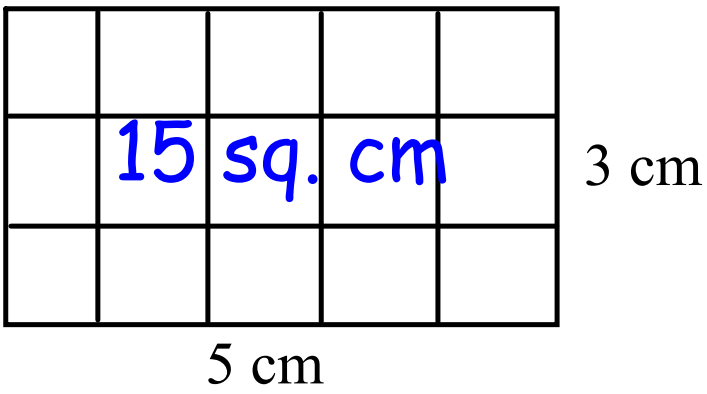

How many square inches will fill a rectangle 6 inches by 2 inches? Sketch the situation.

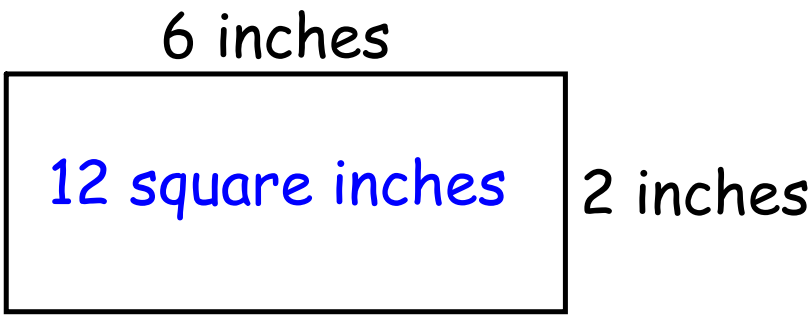

How many square feet will cover a rectangle 60 feet by 20 feet? Find the area.

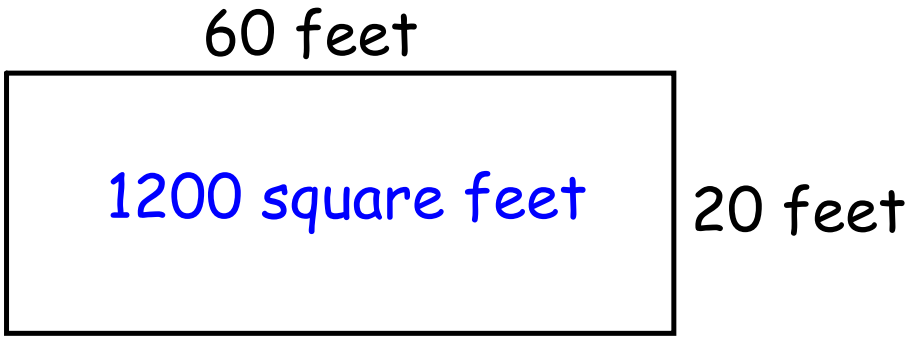