Pre-Algebra Homework 3 Quiz First Name_____ Last _____

1.

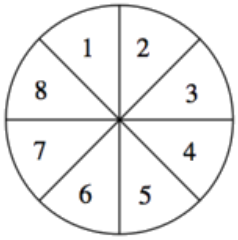

What percent chance is there of spinning a 5 or 6?

2. Find the mean and median: 20 12 7 10 9 14

Mean =

Median =

3.

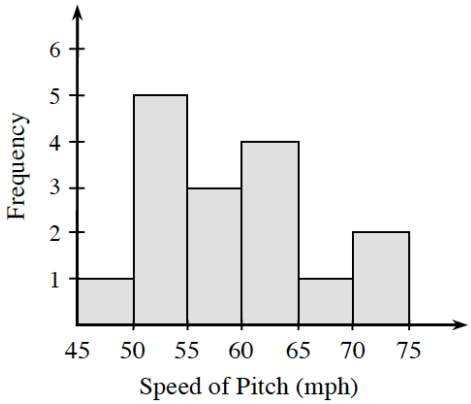

Based on the histogram, what is the probability that Craig will pitch the ball between 50 and 55 miles per hour? Write your probability as a fraction.

4.

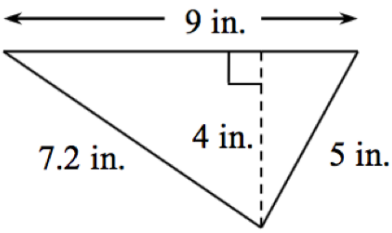

Find the area.

5. Find the area.

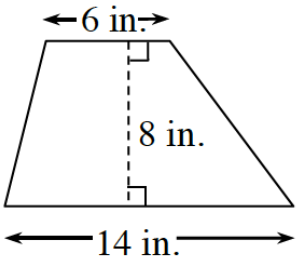

Answers on next page.

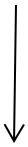

Answers

1. 25%

2. Mean = 12, Median = 11

3. $\frac{5}{16}$

4. 18 in^2

5. 80 in^2